Expressing Fractions as Words

Name:

Write the shaded amount in word form.

Ex) 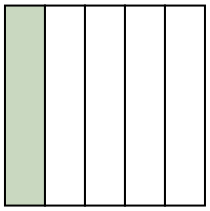

1) 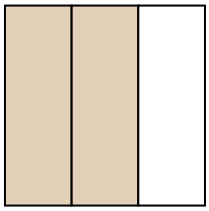

2) 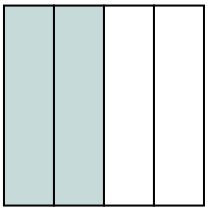

3) 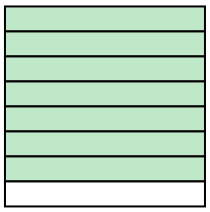

4) 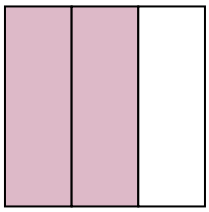

5) 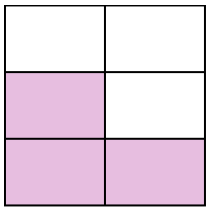

6) 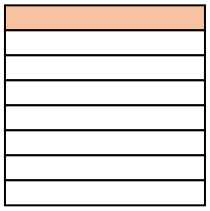

7) 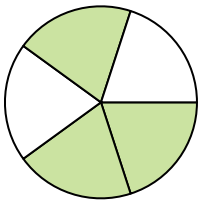

8) 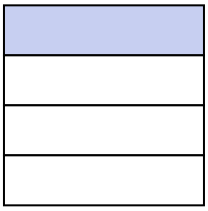

9) 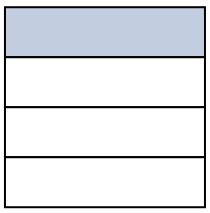

10) 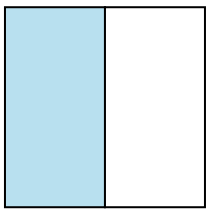

11) 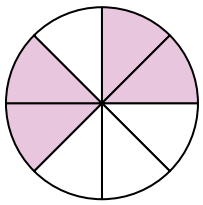

12) 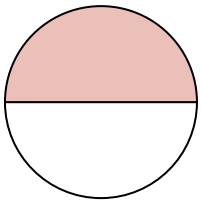

13) 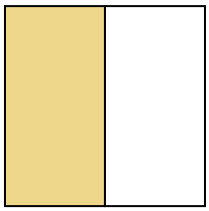

14) 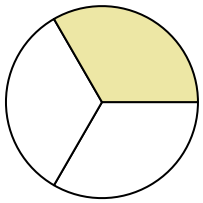

Answers

Ex. one-fifth

1. _____
2. _____
3. _____
4. _____
5. _____
6. _____
7. _____
8. _____
9. _____
10. _____
11. _____
12. _____
13. _____
14. _____

1-10	93	86	79	71	64	57	50	43	36	29
11-14	21	14	7	0						

Expressing Fractions as Words

Name: **Answer Key**

Write the shaded amount in word form.

Ex) 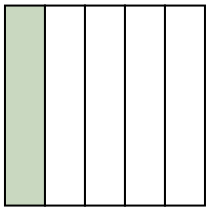

1) 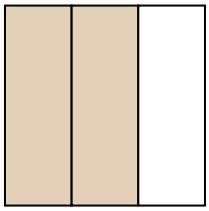

2) 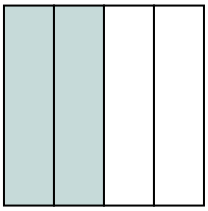

3) 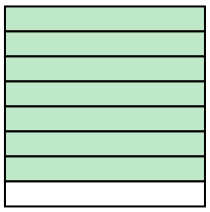

4) 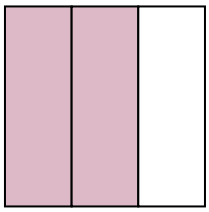

5) 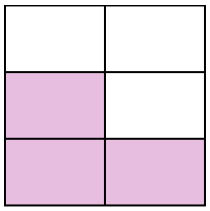

6) 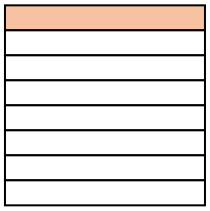

7) 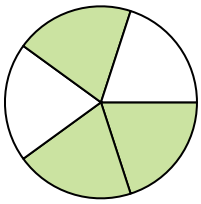

8) 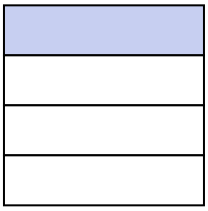

9) 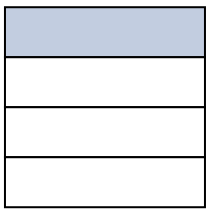

10) 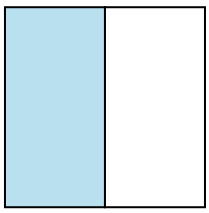

11) 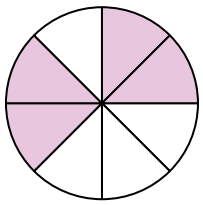

12) 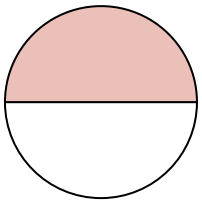

13) 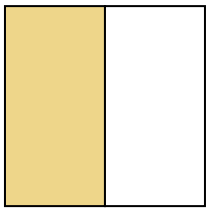

14) 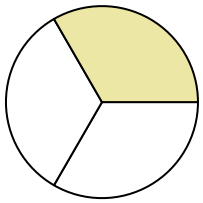

Answers

Ex. one-fifth

1. two-thirds
2. two-fourths
3. seven-eighths
4. two-thirds
5. three-fifths
6. one-eighth
7. three-fifths
8. one-fourth
9. one-fourth
10. one-half
11. four-eighths
12. one-half
13. one-half
14. one-third

1-10	93	86	79	71	64	57	50	43	36	29
11-14	21	14	7	0						