Rewriting Multiplication Problems

Name:

Express each set as a multiplication problem.

Ex)

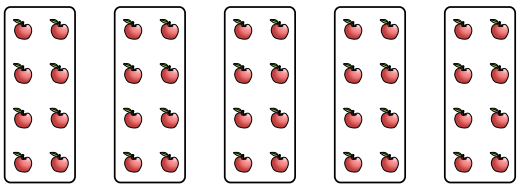

1)

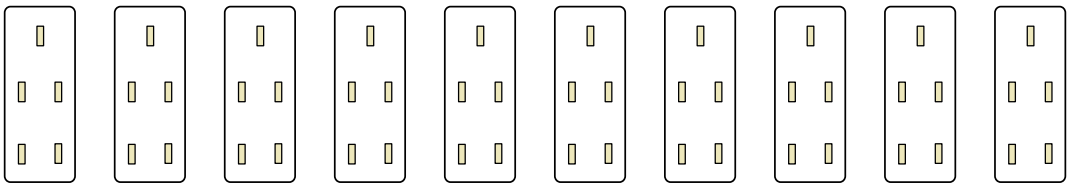

2)

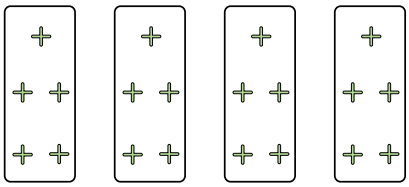

3)

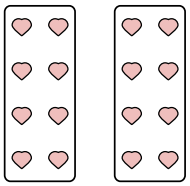

4)

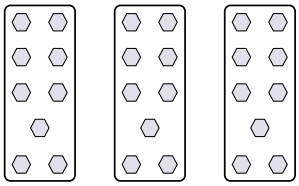

5)

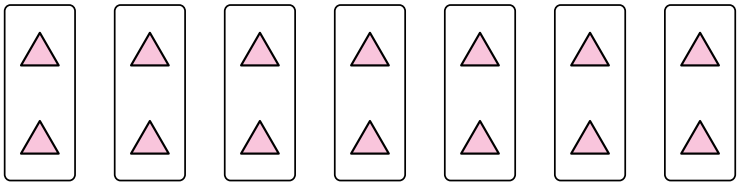

6)

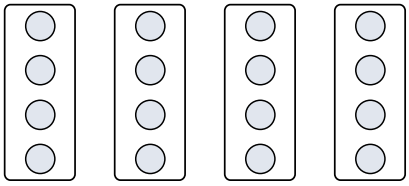

7)

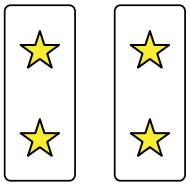

8)

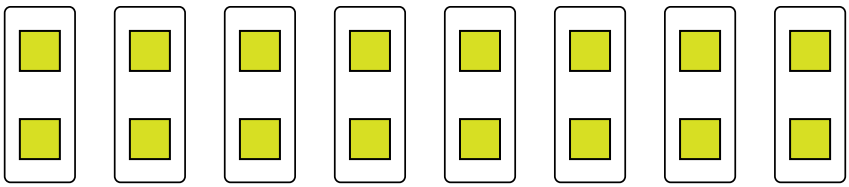

Answers

Ex. 5×8=40

1. _____

2. _____

3. _____

4. _____

5. _____

6. _____

7. _____

8. _____

1-8	88	75	63	50	38	25	13	0

Rewriting Multiplication Problems

Name: **Answer Key**

Express each set as a multiplication problem.

Ex)

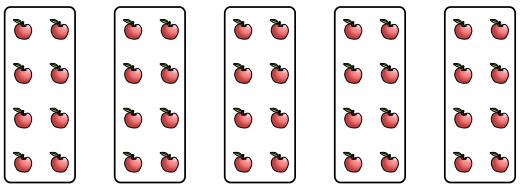

1)

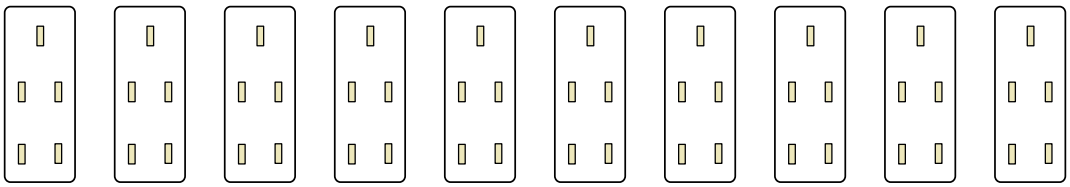

2)

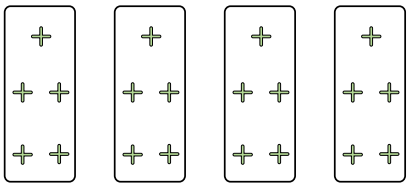

3)

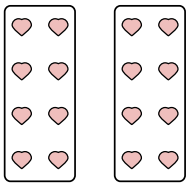

4)

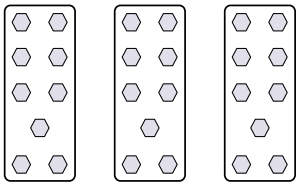

5)

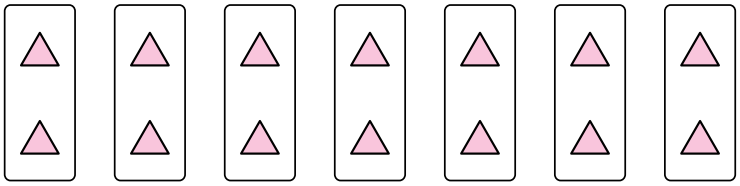

6)

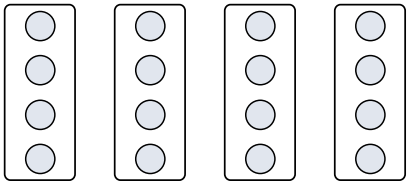

7)

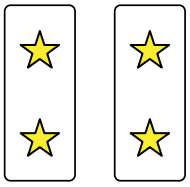

8)

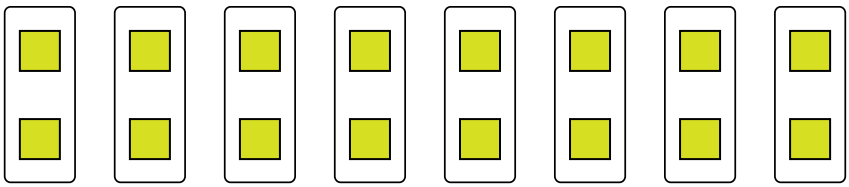

Answers

Ex. 5×8=40

1. 10×5=50
2. 4×5=20
3. 2×8=16
4. 3×9=27
5. 7×2=14
6. 4×4=16
7. 2×2=4
8. 8×2=16

1-8	88	75	63	50	38	25	13	0