Identifying Irregular Shapes

Name:

Identify the type of shape shown.

1)

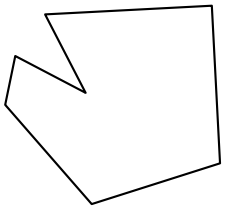

2)

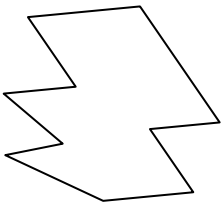

3)

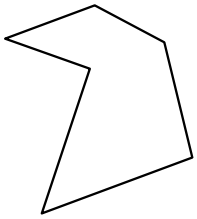

4)

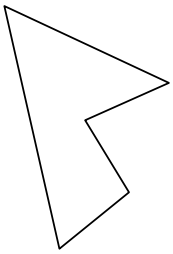

5)

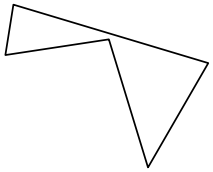

6)

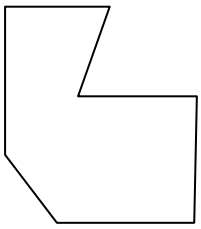

7)

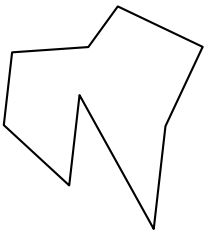

8)

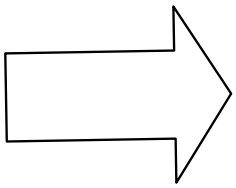

9)

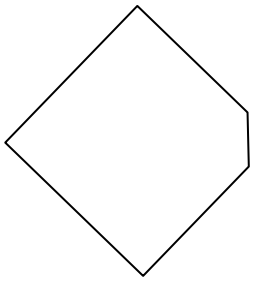

10)

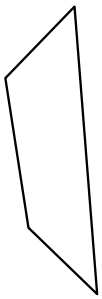

11)

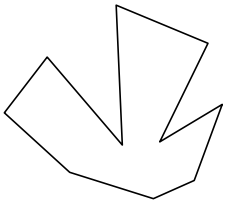

12)

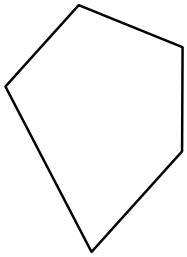

13)

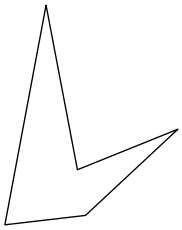

14)

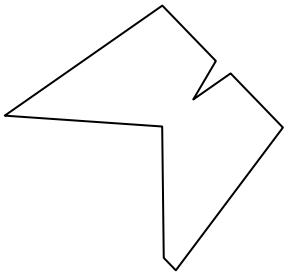

15)

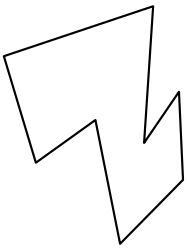

16)

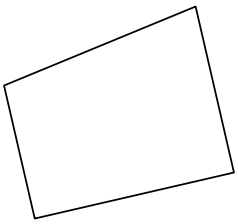

17)

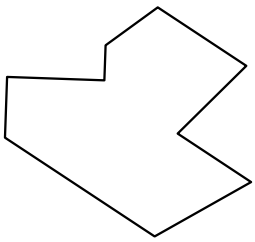

18)

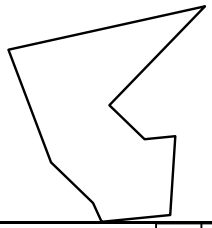

Answers

1. _____
2. _____
3. _____
4. _____
5. _____
6. _____
7. _____
8. _____
9. _____
10. _____
11. _____
12. _____
13. _____
14. _____
15. _____
16. _____
17. _____
18. _____
19. _____
20. _____
21.

1-10	93	87	80	73	67	60	53	47	40	33
11-15	27	20	13	7	0					

Identifying Irregular Shapes

Name: **Answer Key**

Identify the type of shape shown.

1) 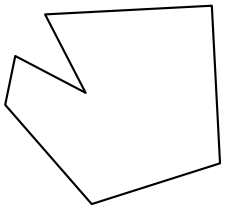

2) 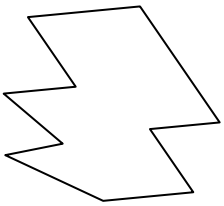

3) 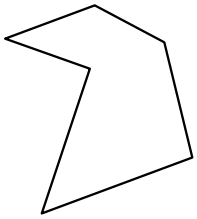

4) 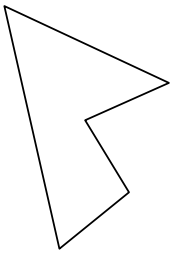

5) 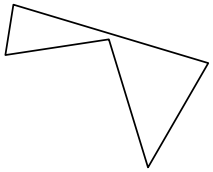

6) 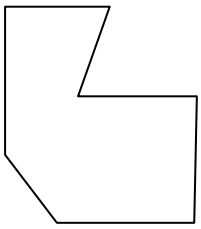

7) 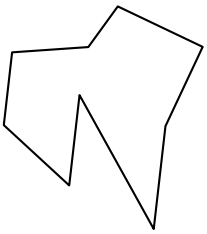

8) 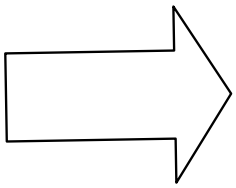

9) 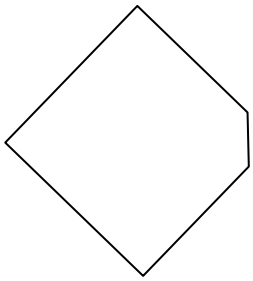

10) 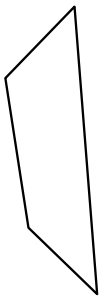

11) 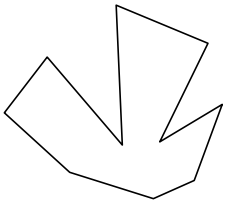

12) 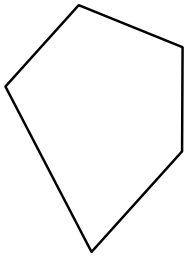

13) 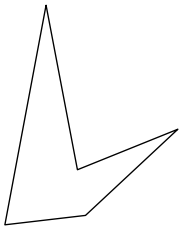

14) 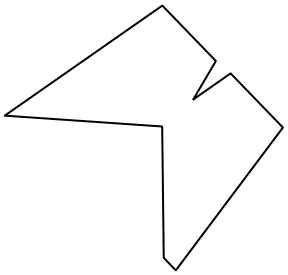

15) 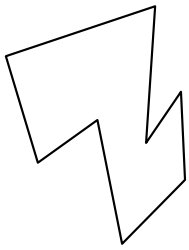

16) 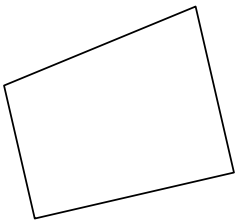

17) 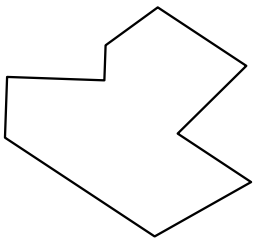

18) 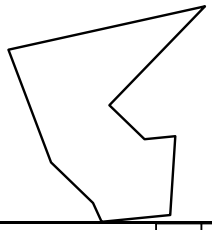

Answers

1. heptagon
2. decagon
3. hexagon
4. pentagon
5. pentagon
6. heptagon
7. nonagon
8. heptagon
9. pentagon
10. quadrilateral
11. decagon
12. pentagon
13. pentagon
14. nonagon
15. octagon
16. quadrilateral
17. nonagon
18. nonagon
19. octagon
20. quadrilateral
21. octagon

1-10	93	87	80	73	67	60	53	47	40	33
11-15	27	20	13	7	0					