Creating Clocks Name:

Draw the hour and minute hand on the clock so it represents the time shown.

1) 7:18

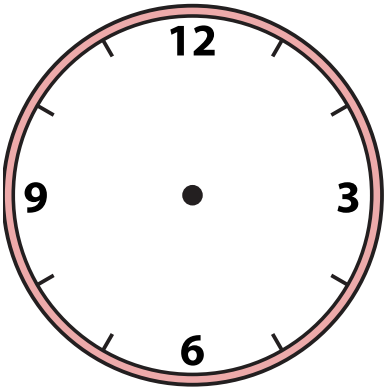

2)

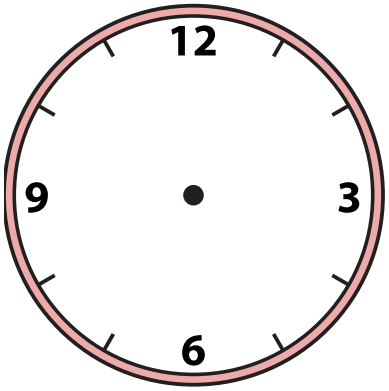

11:21

3)

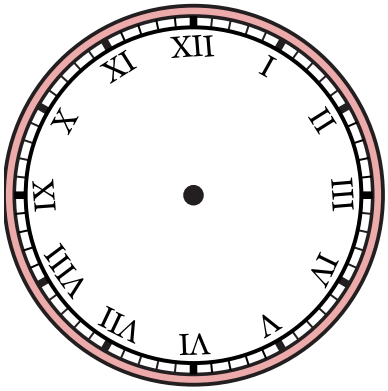

12:47

4) 7:49

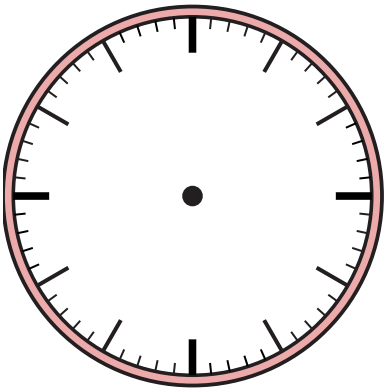

5) 5:36

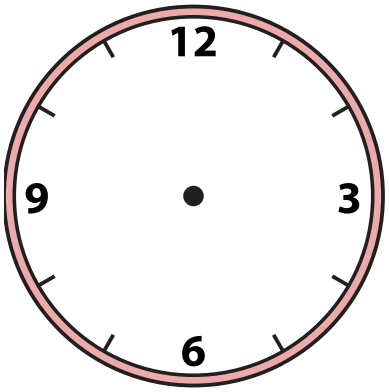

6) 6:14

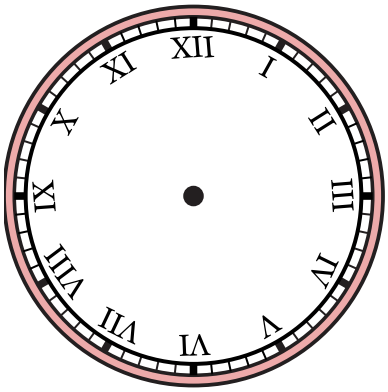

7) 2:07

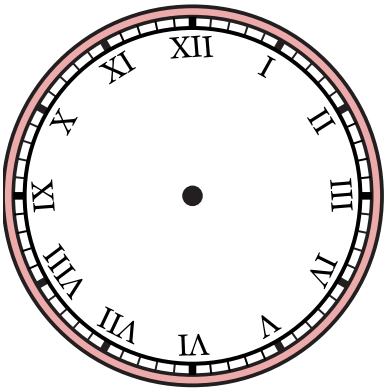

8) 3:02

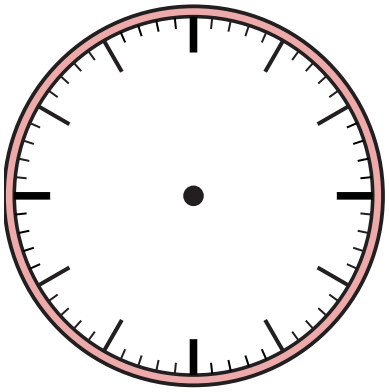

9) 9:15

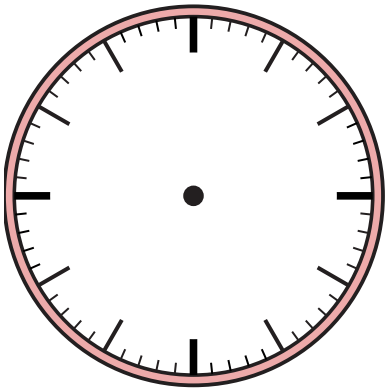

Creating Clocks Name: **Answer Key**

Draw the hour and minute hand on the clock so it represents the time shown.

1) 7:18

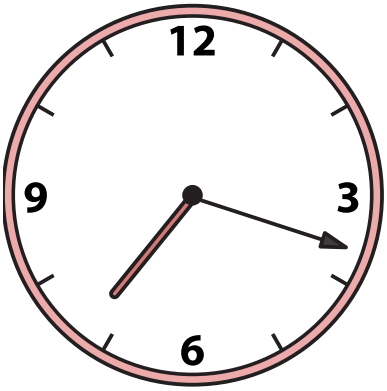

2)

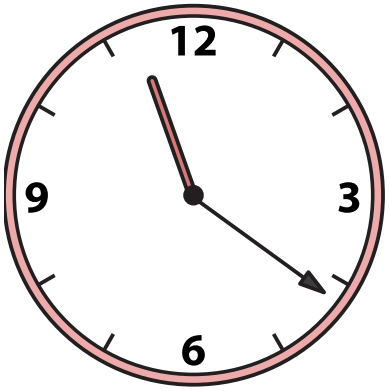

11:21

3)

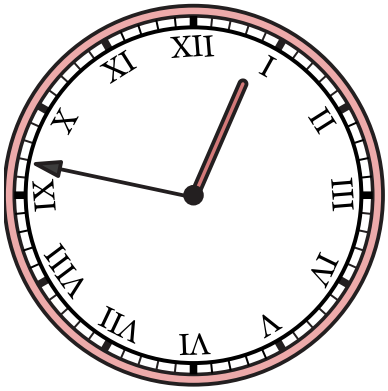

12:47

4) 7:49

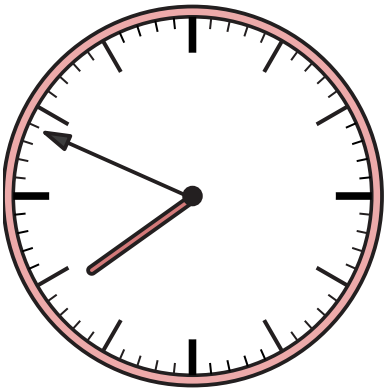

5) 5:36

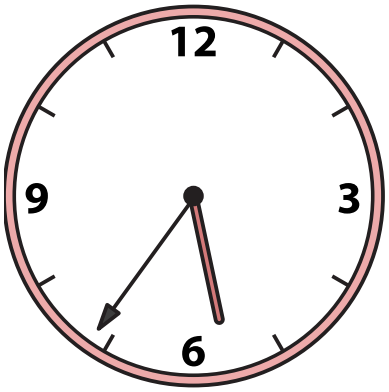

6) 6:14

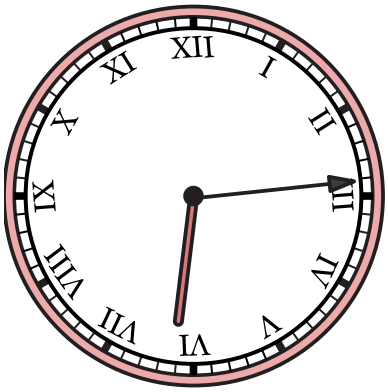

7) 2:07

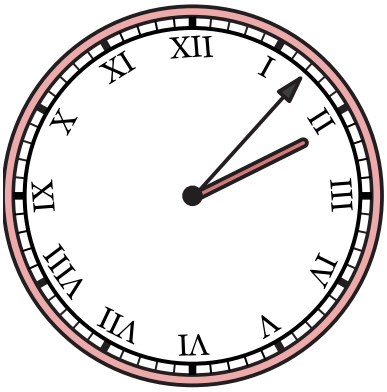

8) 3:02

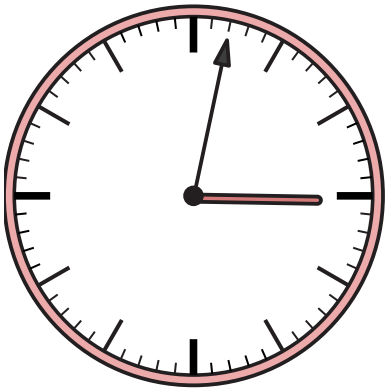

9) 9:15

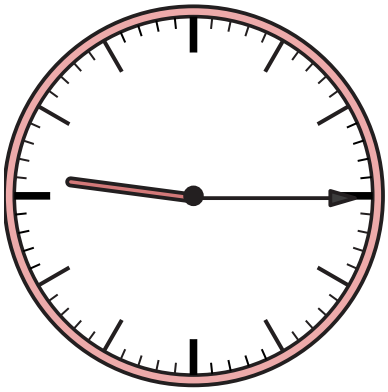