Identifying Quantity with 100 blocks

Name:

Use the blocks to determine the total quantities.

Ex) 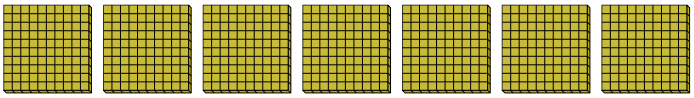

7 hundreds = 70 tens = 700 ones

1) 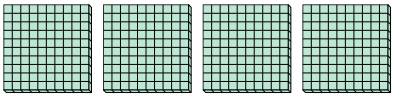

_____ hundreds = _____ tens = _____ ones

2) 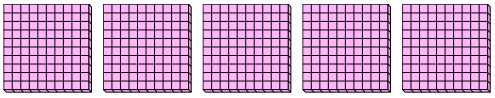

_____ hundreds = _____ tens = _____ ones

3) 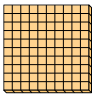

_____ hundreds = _____ tens = _____ ones

4) 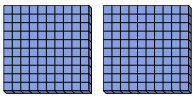

_____ hundreds = _____ tens = _____ ones

5) 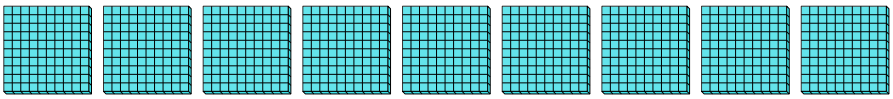

_____ hundreds = _____ tens = _____ ones

6) 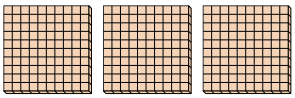

_____ hundreds = _____ tens = _____ ones

7) 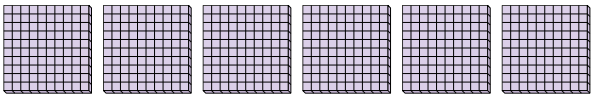

_____ hundreds = _____ tens = _____ ones

8) 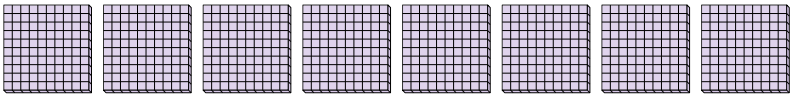

_____ hundreds = _____ tens = _____ ones

Answers

Ex.	7	70	700
1.			
2.			
3.			
4.			
5.			
6.			
7.			
8.			

1-8	88	75	63	50	38	25	13	0

Identifying Quantity with 100 blocks

Name: **Answer Key**

Use the blocks to determine the total quantities.

Ex)

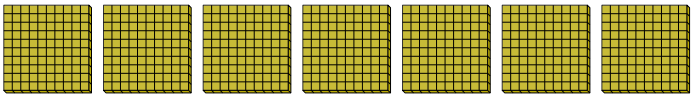

7 hundreds = 70 tens = 700 ones

1)

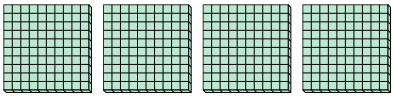

4 hundreds = 40 tens = 400 ones

2)

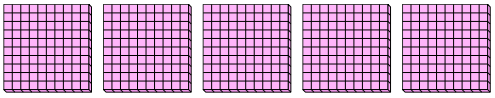

5 hundreds = 50 tens = 500 ones

3)

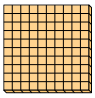

1 hundreds = 10 tens = 100 ones

4)

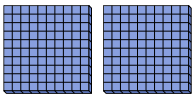

2 hundreds = 20 tens = 200 ones

5)

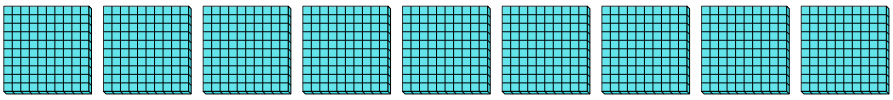

9 hundreds = 90 tens = 900 ones

6)

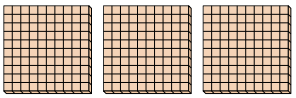

3 hundreds = 30 tens = 300 ones

7)

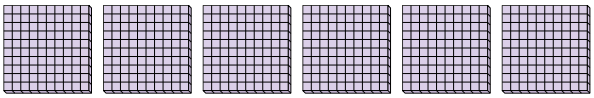

6 hundreds = 60 tens = 600 ones

8)

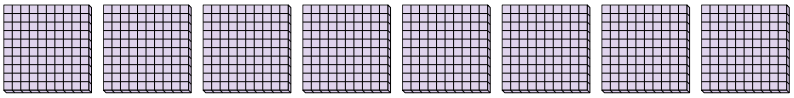

8 hundreds = 80 tens = 800 ones

Answers

Ex.	7	70	700
1.	4	40	400
2.	5	50	500
3.	1	10	100
4.	2	20	200
5.	9	90	900
6.	3	30	300
7.	6	60	600
8.	8	80	800

1-8	88	75	63	50	38	25	13	0