Reading a Venn Diagram

Name:

Use the diagram to solve each problem.

1)

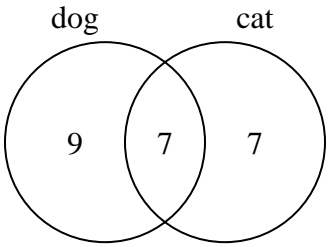

The diagram below shows the pets students in a class owned.

How many people had a dog?

2)

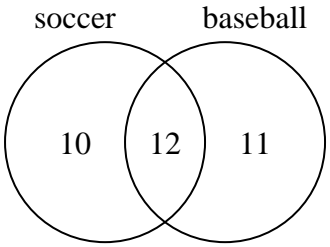

The diagram below shows the sports people watched.

How many people only watched baseball?

3)

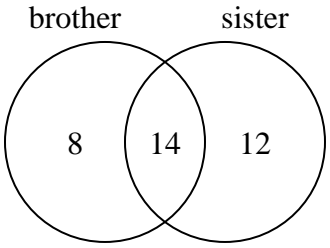

The diagram below shows the gender of students siblings.

How many students had only a brother?

4)

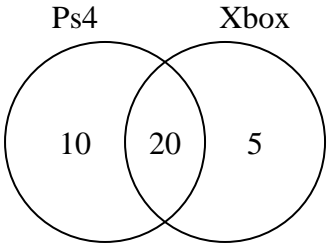

The diagram below shows the game consoles students owned.

How many people owned both a Ps4 and a Xbox?

5)

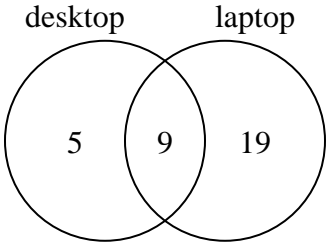

The diagram below shows the types of computers students owned.

How many students owned a desktop computer?

6)

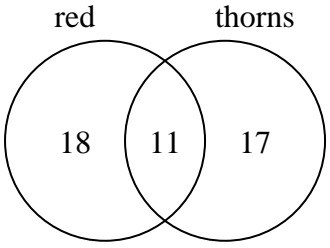

The diagram below shows the attributes of flowers in a flower shop.

How many flowers were red?

Answers

1. _____
2. _____
3. _____
4. _____
5. _____
6. _____

Reading a Venn Diagram

Name: **Answer Key**

Use the diagram to solve each problem.

1)

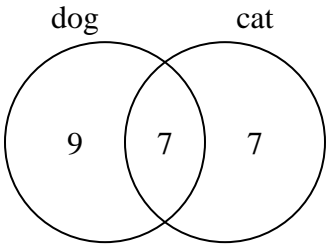

The diagram below shows the pets students in a class owned.

How many people had a dog?

2)

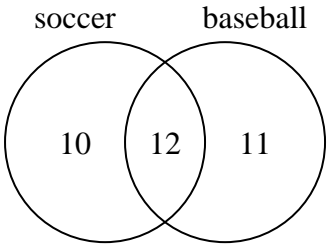

The diagram below shows the sports people watched.

How many people only watched baseball?

3)

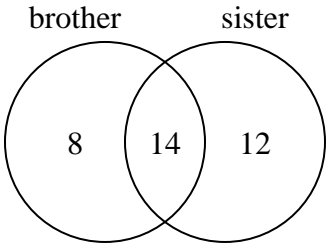

The diagram below shows the gender of students siblings.

How many students had only a brother?

4)

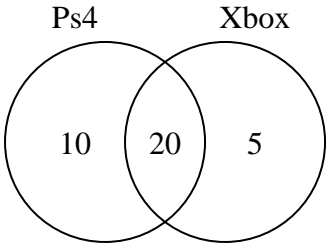

The diagram below shows the game consoles students owned.

How many people owned both a Ps4 and a Xbox?

5)

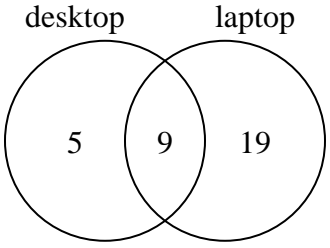

The diagram below shows the types of computers students owned.

How many students owned a desktop computer?

6)

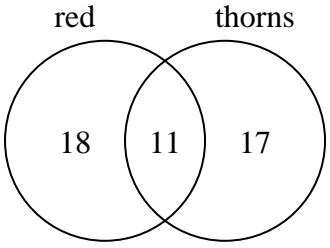

The diagram below shows the attributes of flowers in a flower shop.

How many flowers were red?

Answers

1. 16
2. 11
3. 8
4. 20
5. 14
6. 29